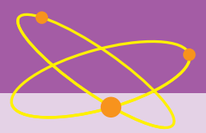

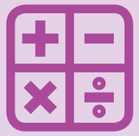

Addition

Night Animals!

Count the animals in each group. Write the numbers and the total.

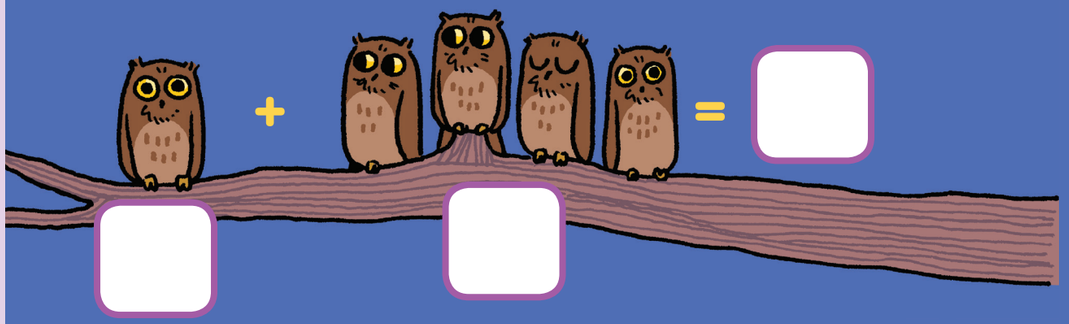

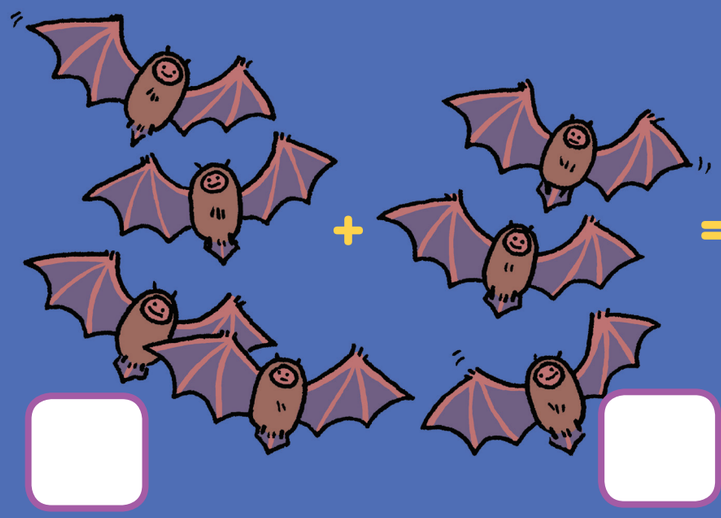

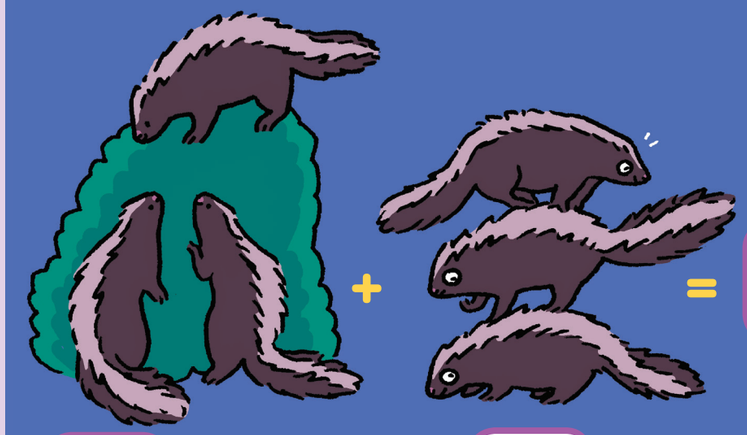

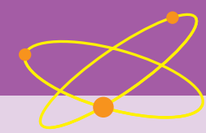

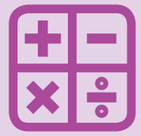

Addition

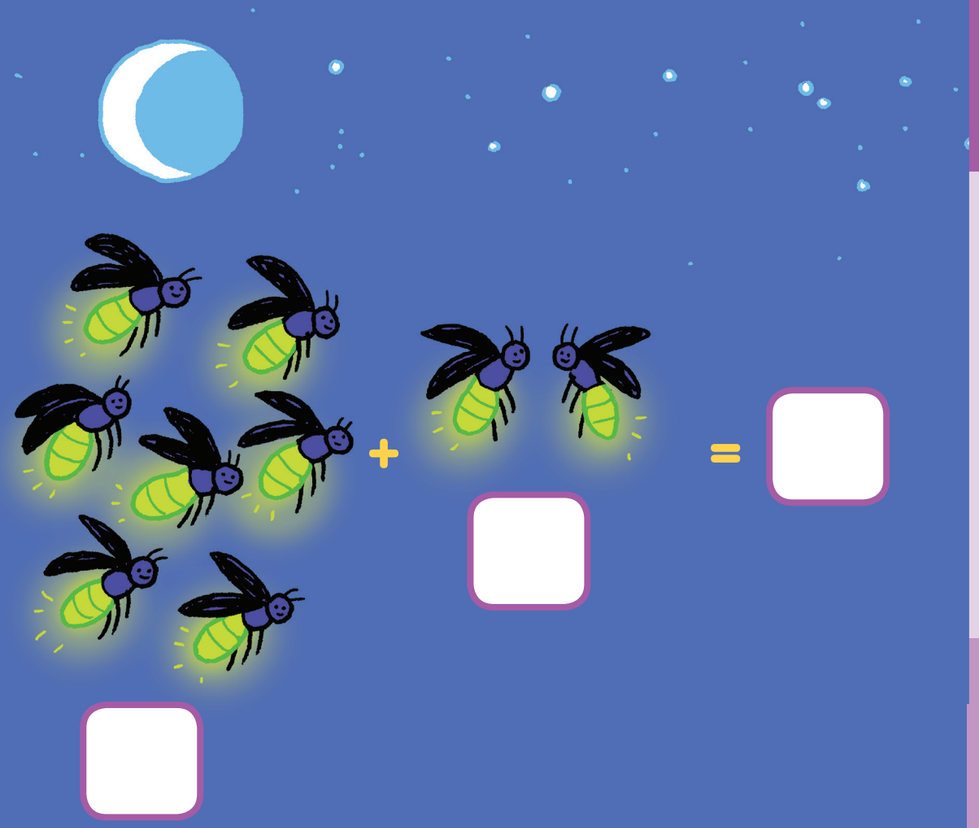

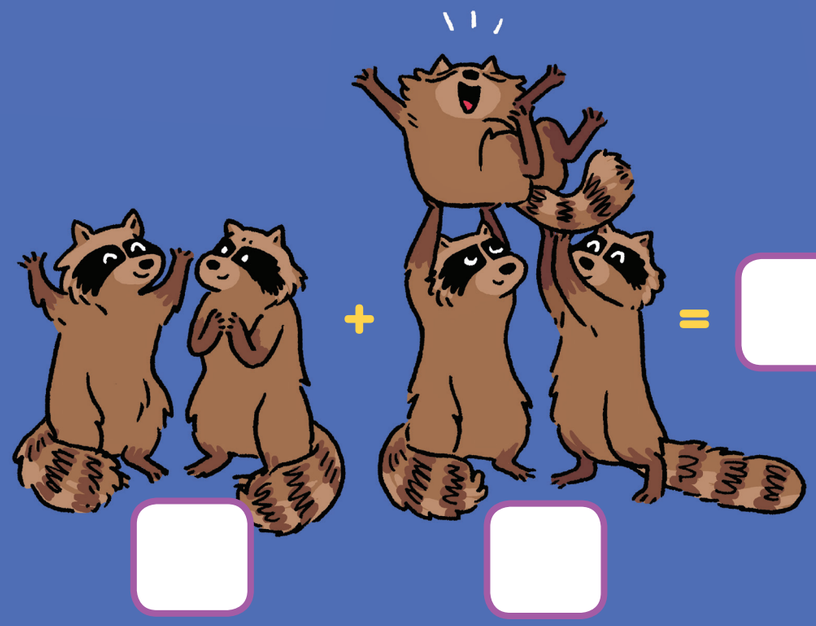

Upon completion, add these stickers to your path on the map!

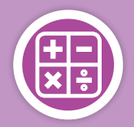

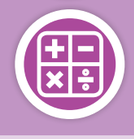

BONUS: Draw one more raccoon in the group above. Now how many raccoons are there in all?

Then add this sticker to your map!

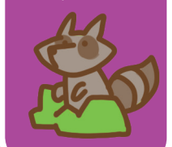