Fruitilicious

Write out the multiplication problems needed to find the number of seeds in each bowl of fruit. Solve the problems. Circle the bowl that has the most seeds.

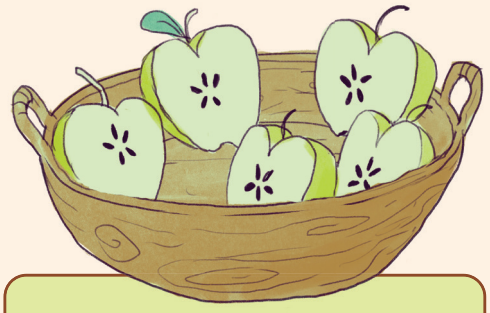

5 × 5 = 25

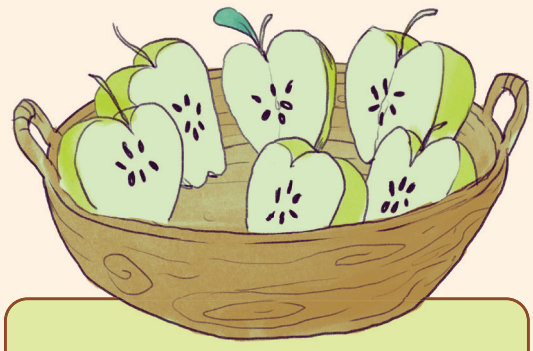

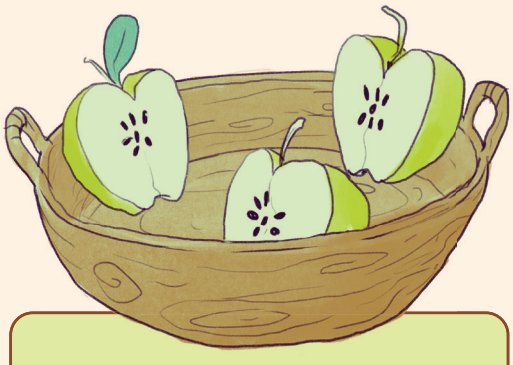

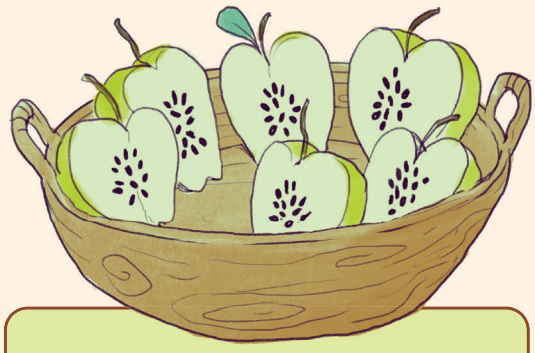

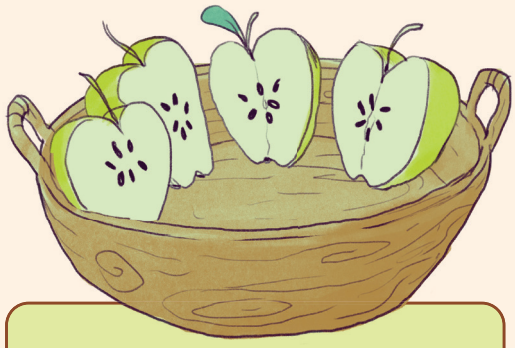

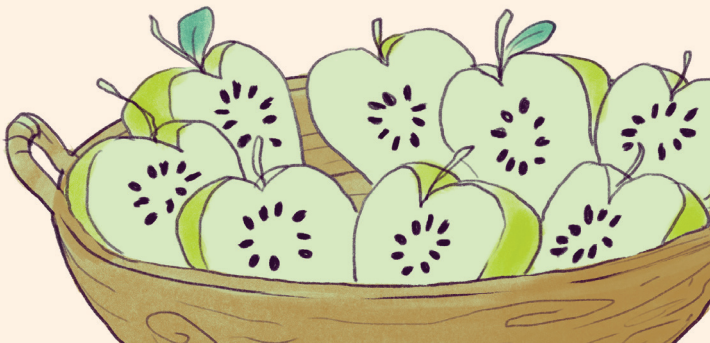

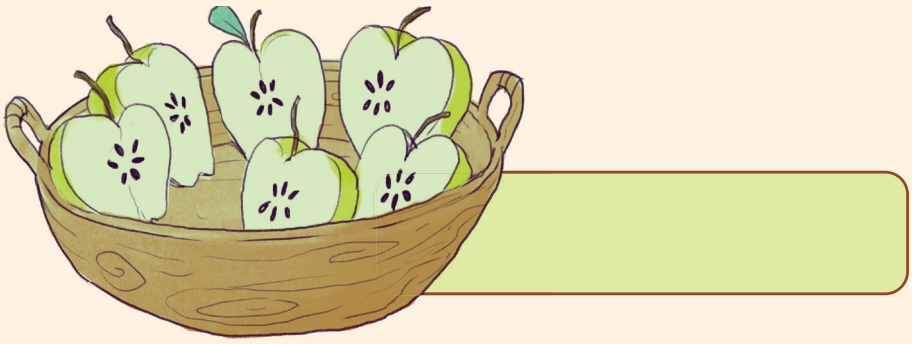

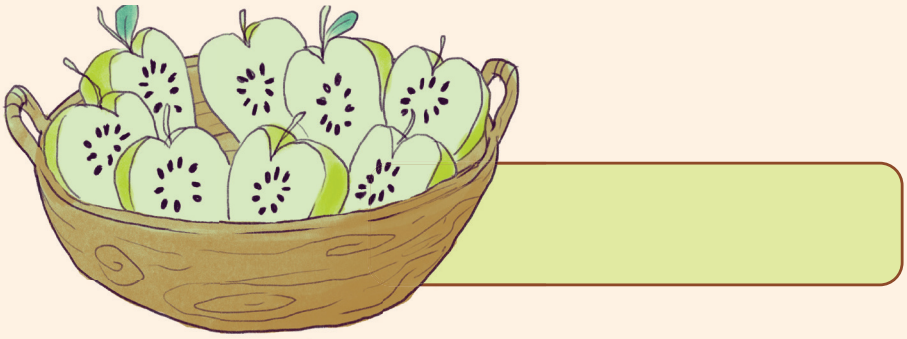

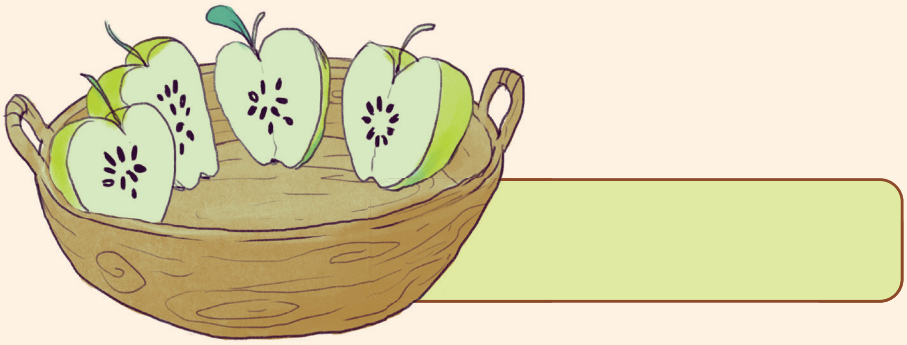

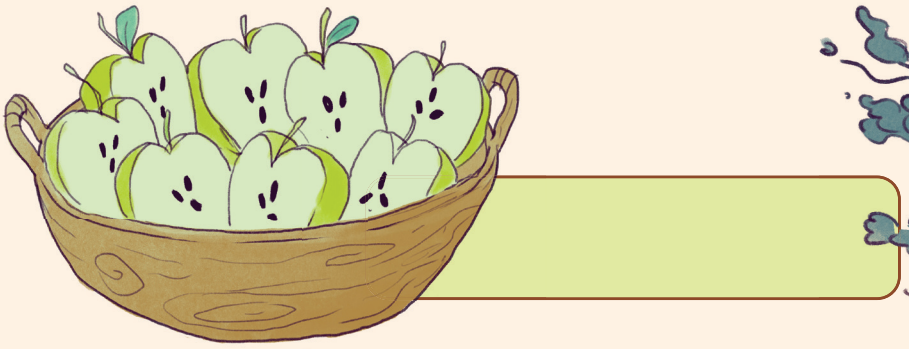

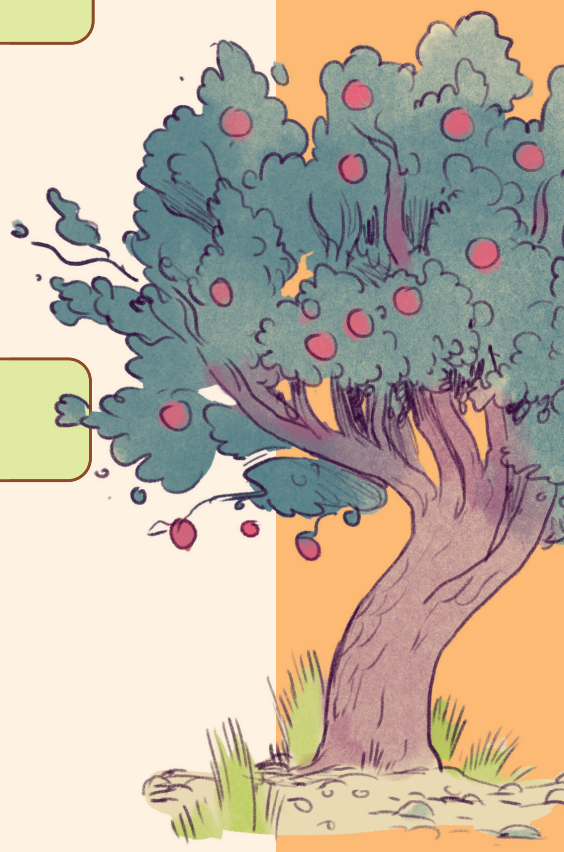